FINESTRE CURIOSINE

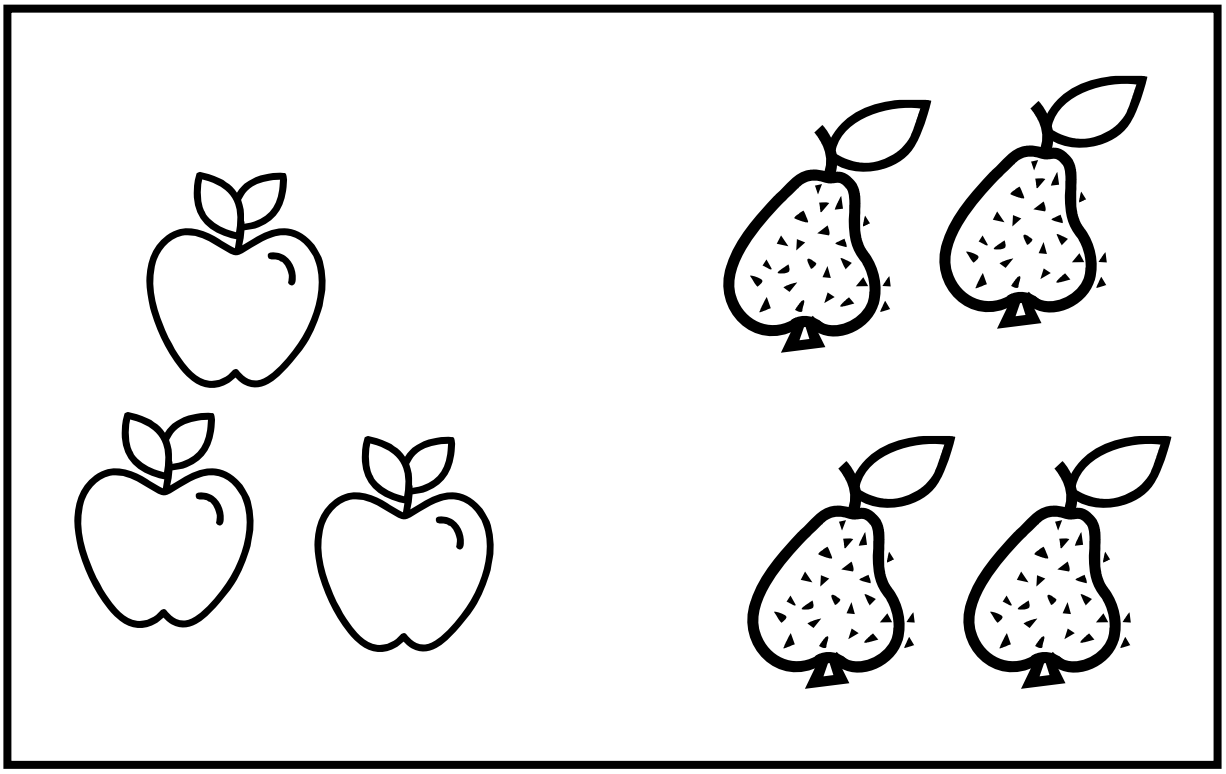

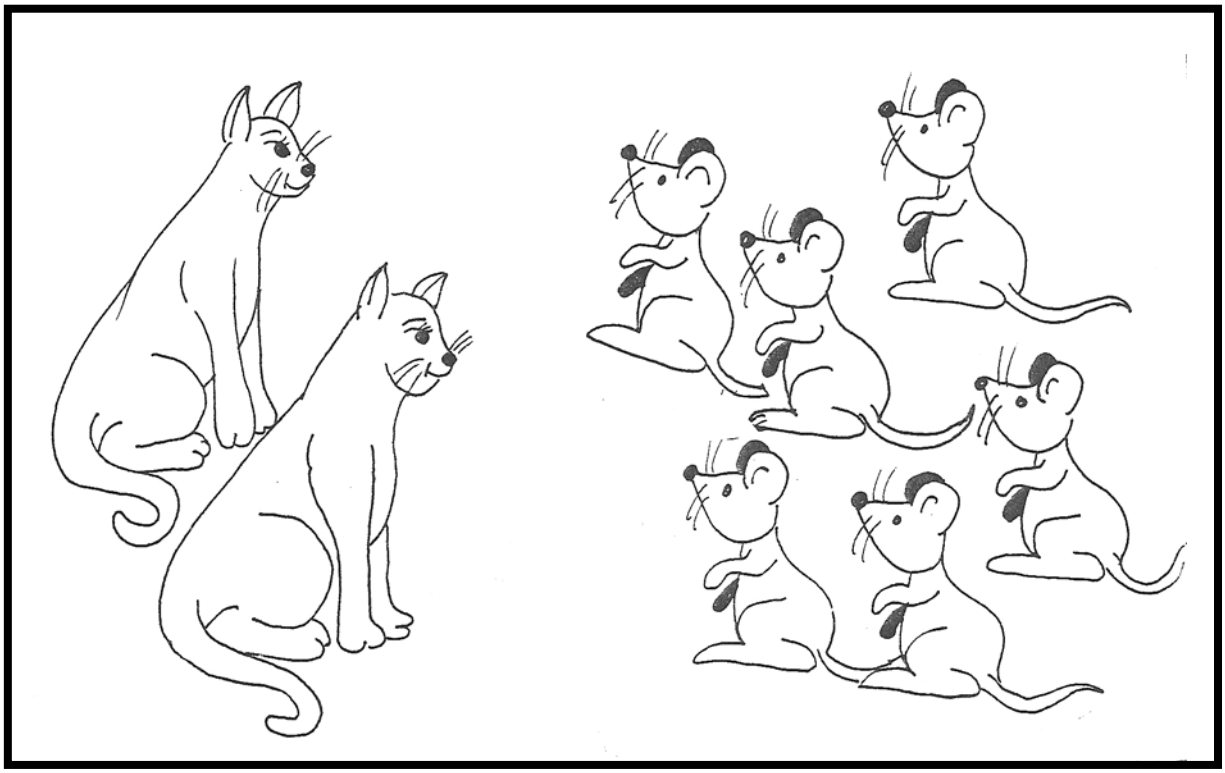

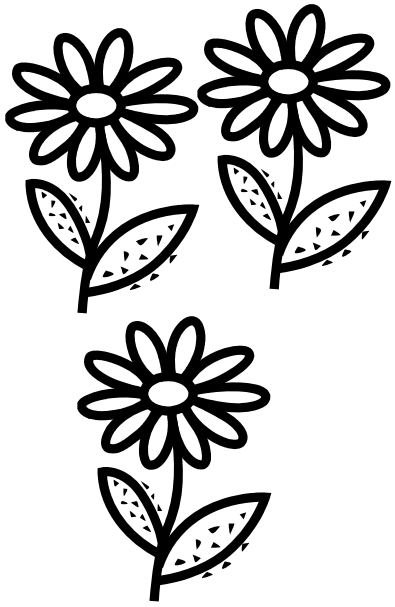

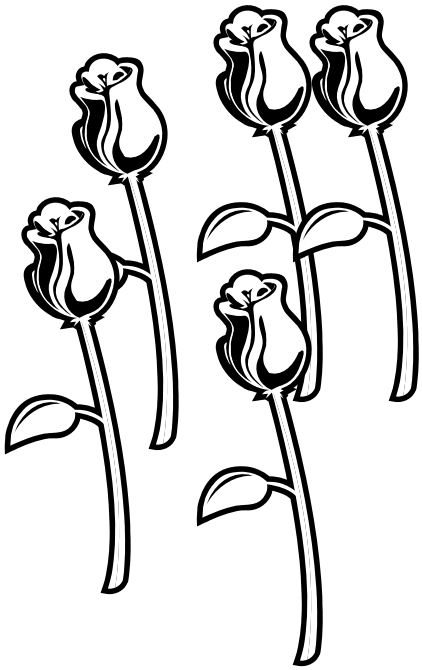

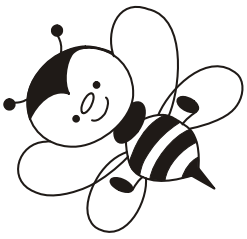

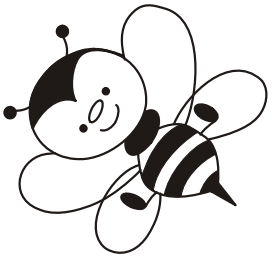

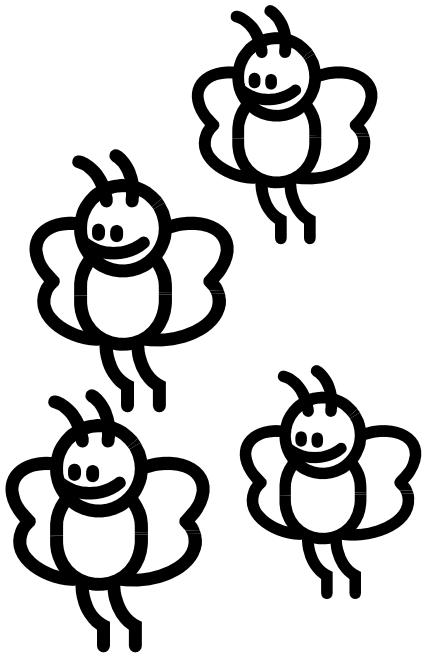

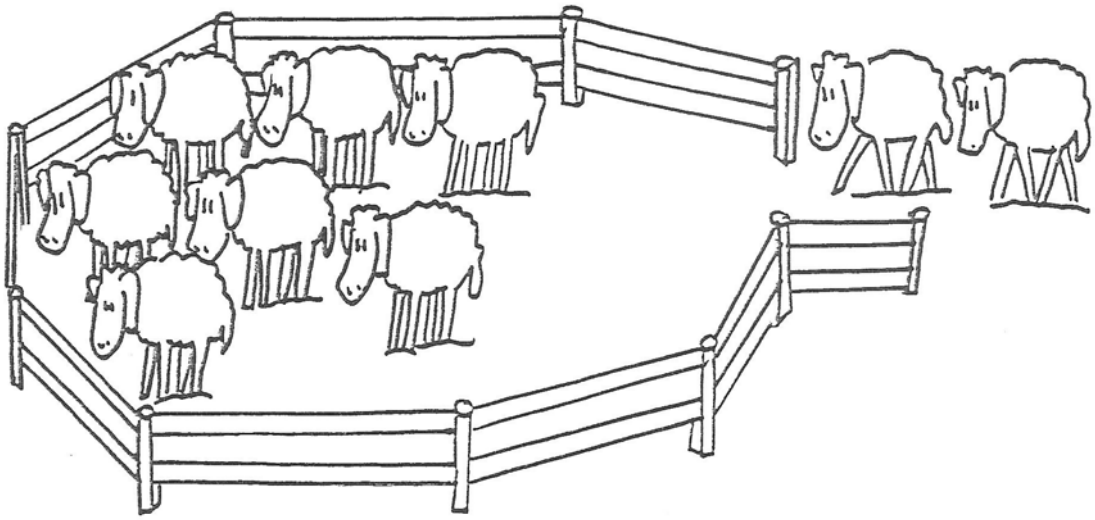

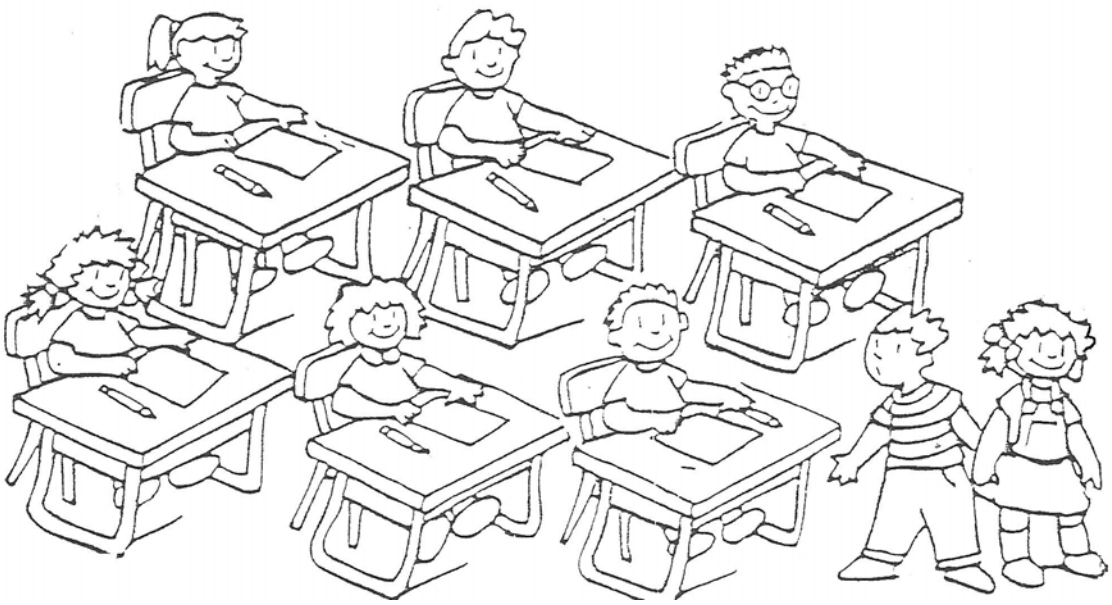

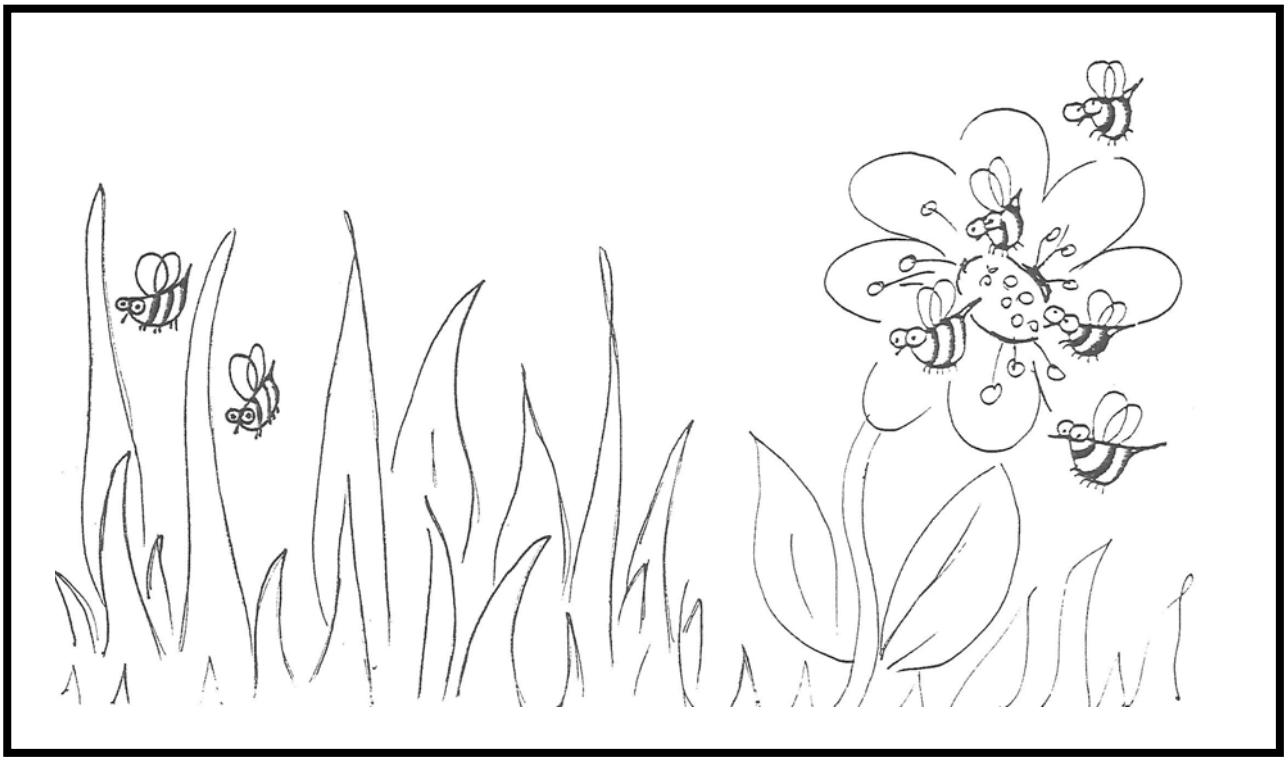

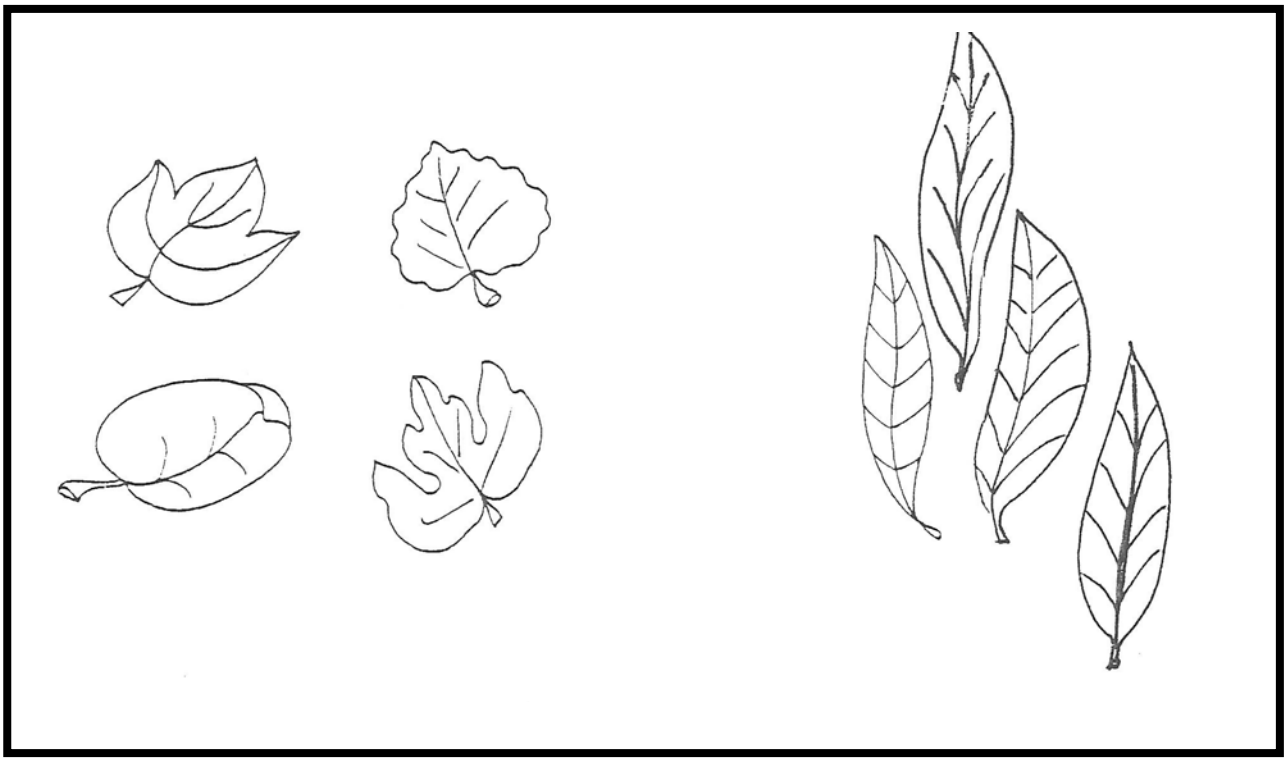

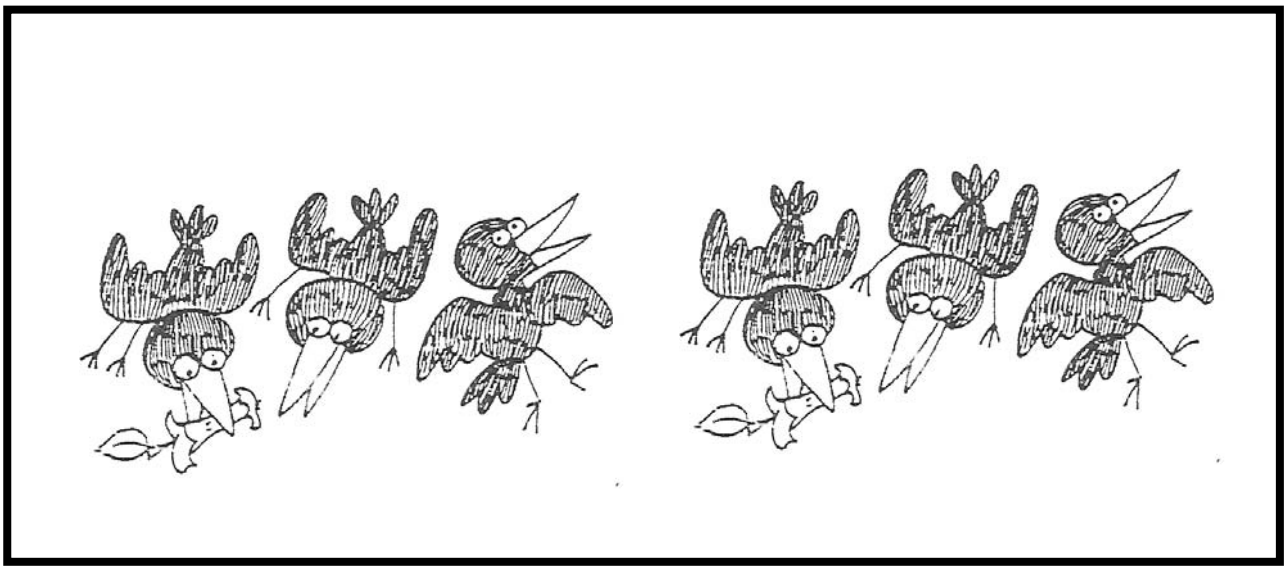

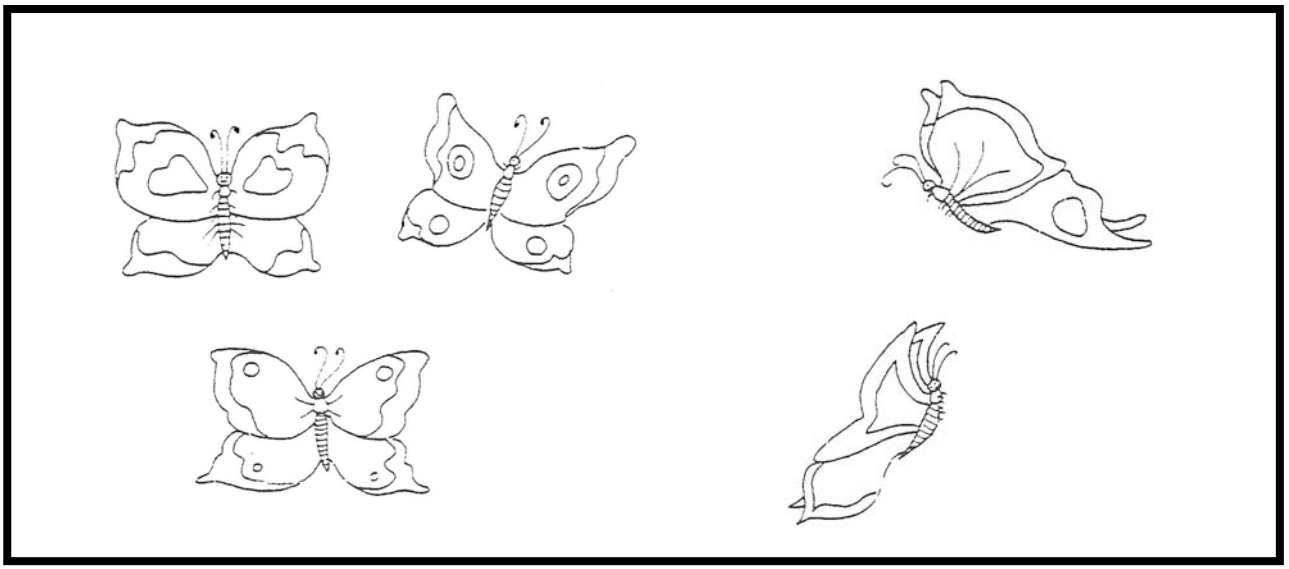

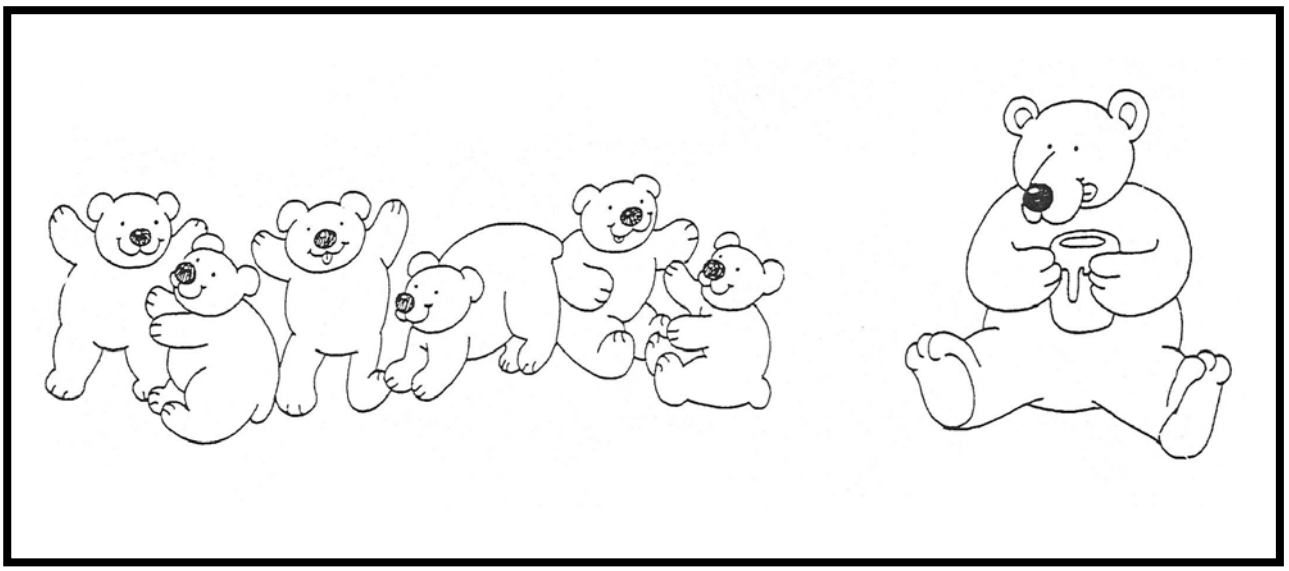

MINI FINESTRE CURIOSINE

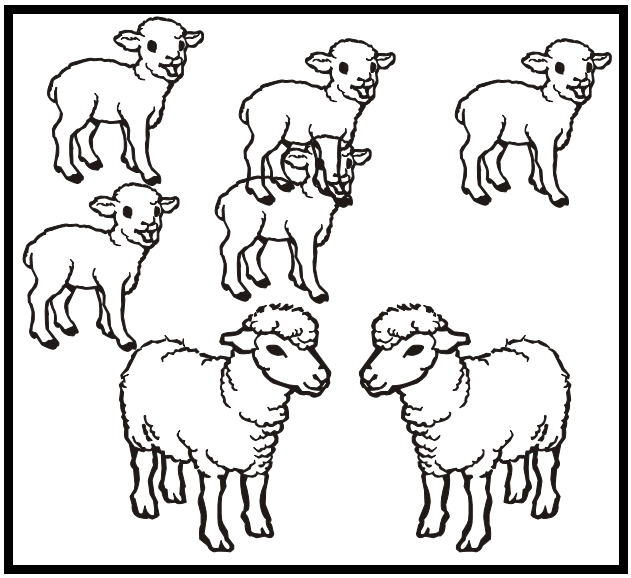

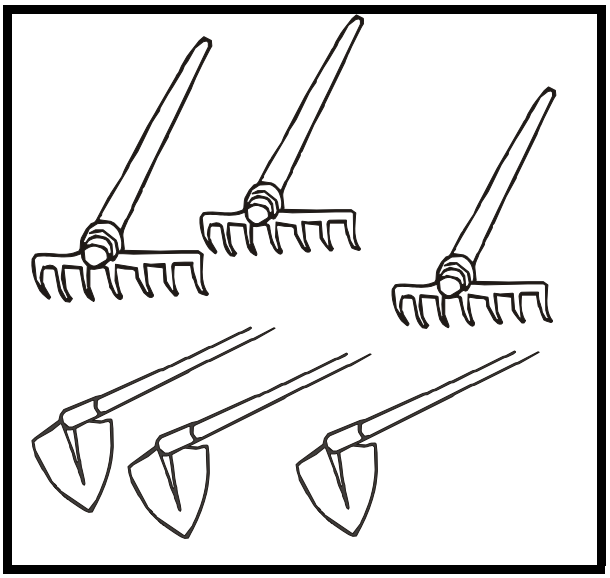

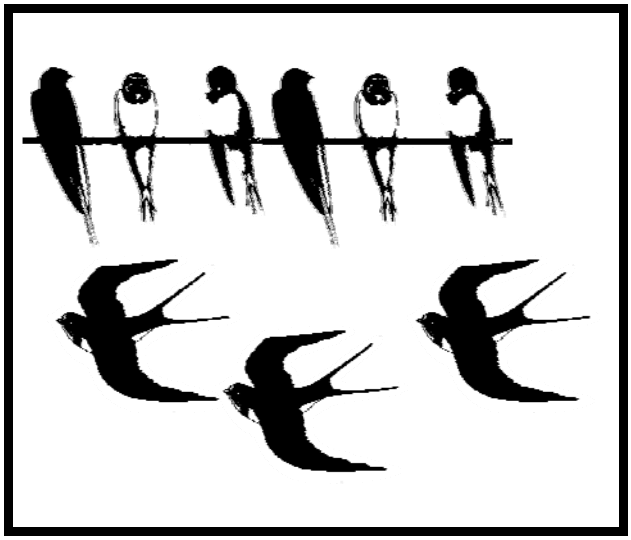

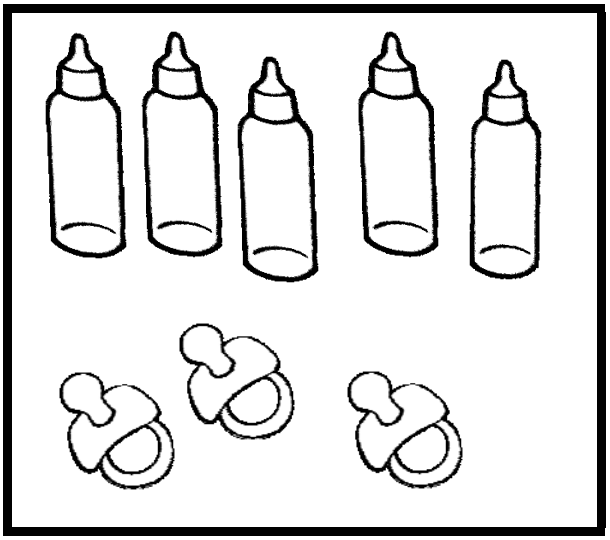

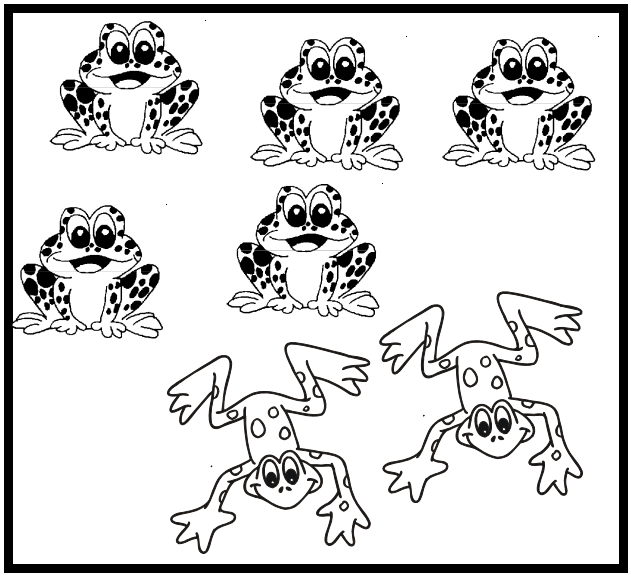

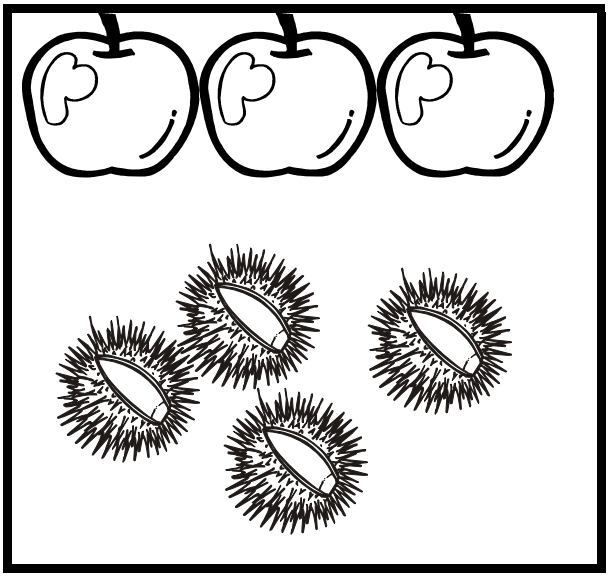

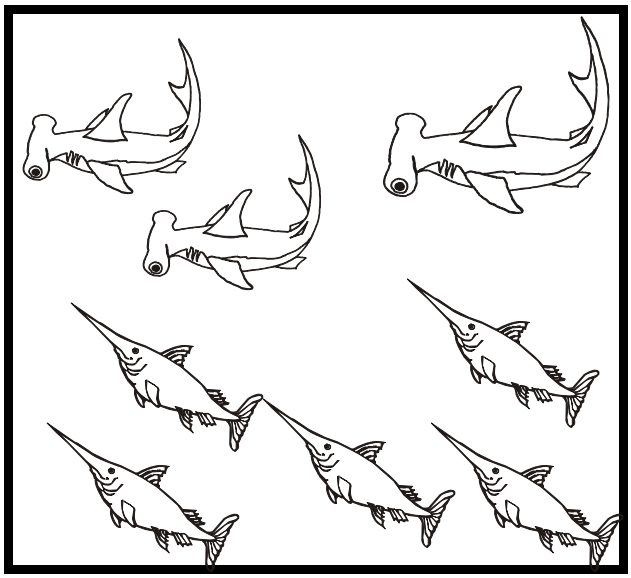

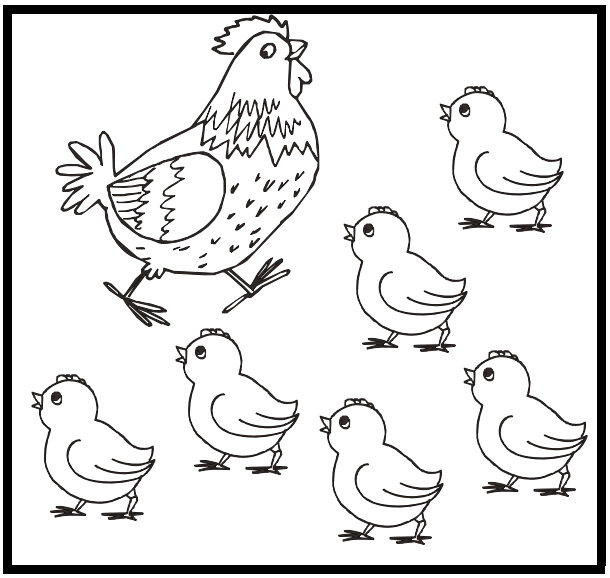

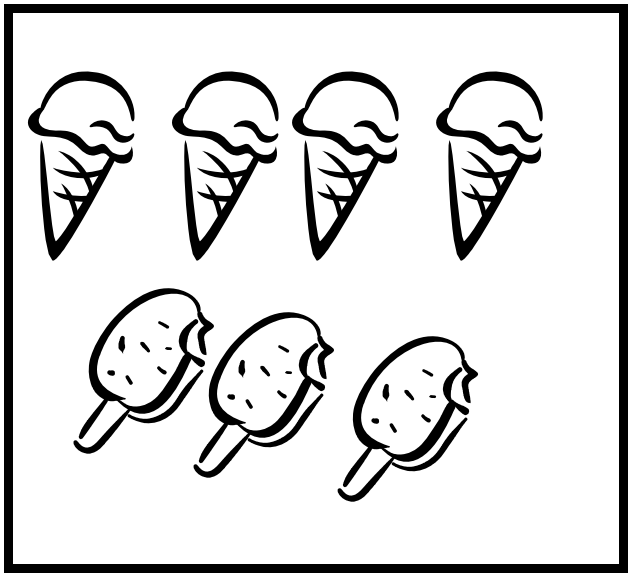

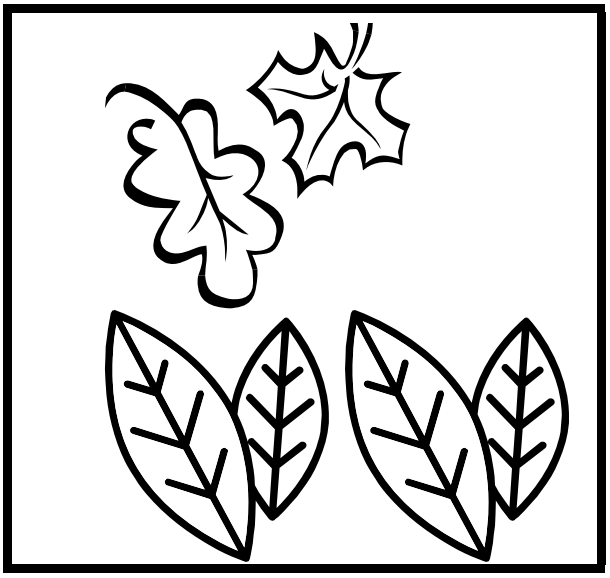

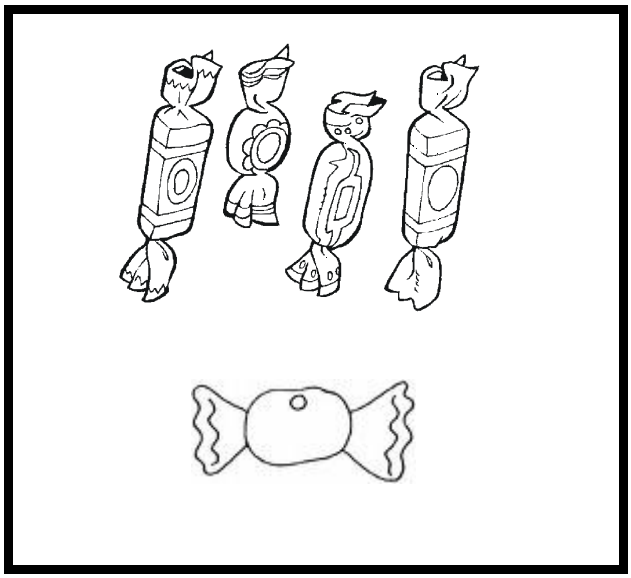

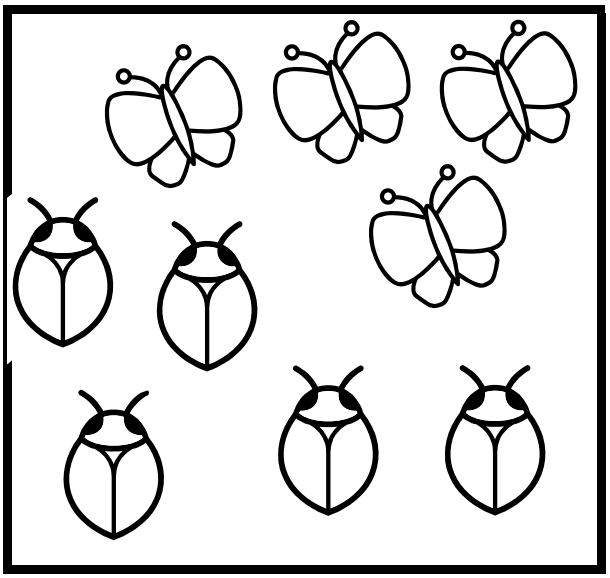

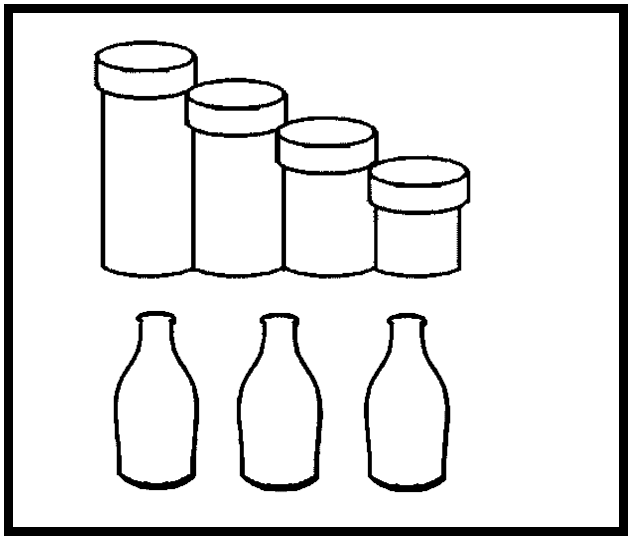

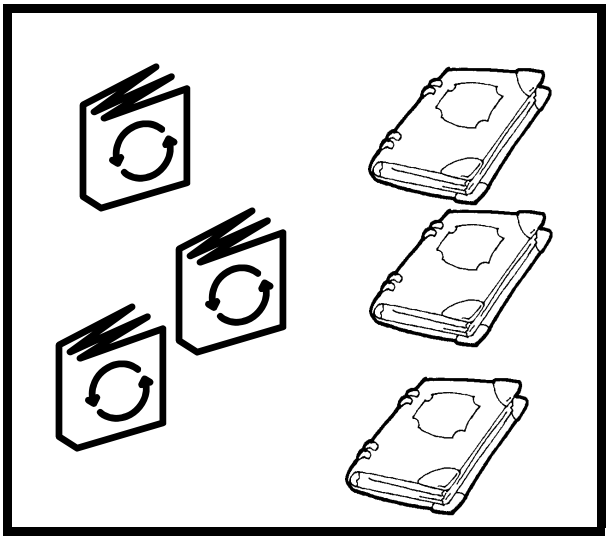

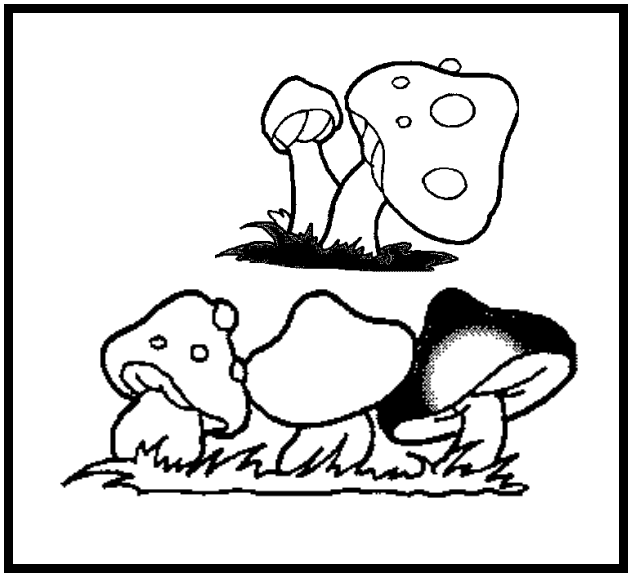

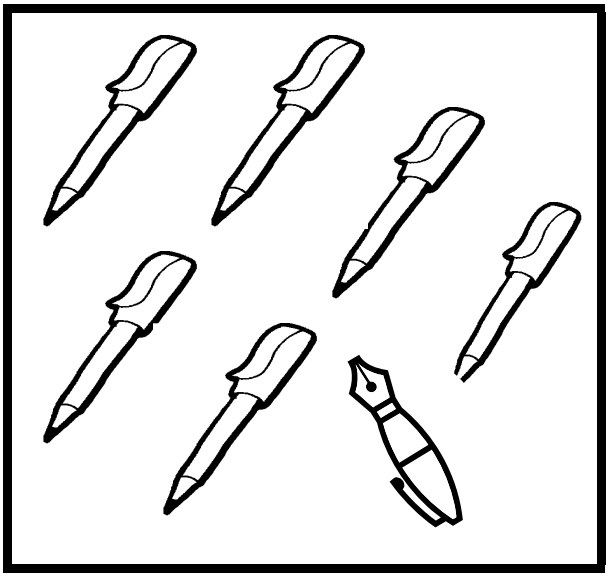

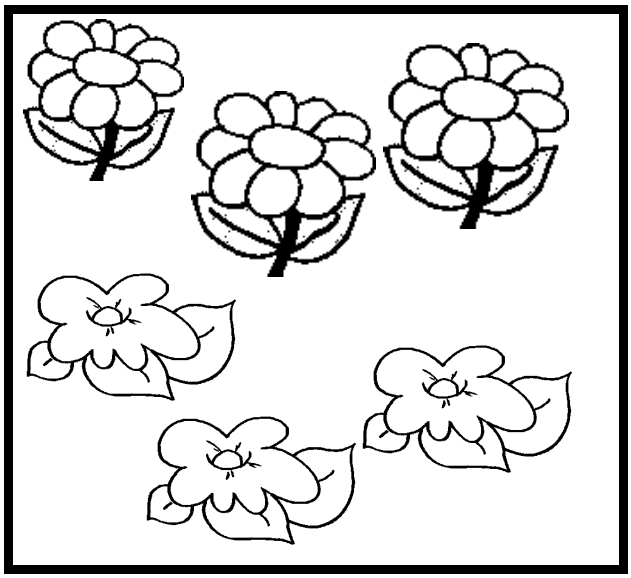

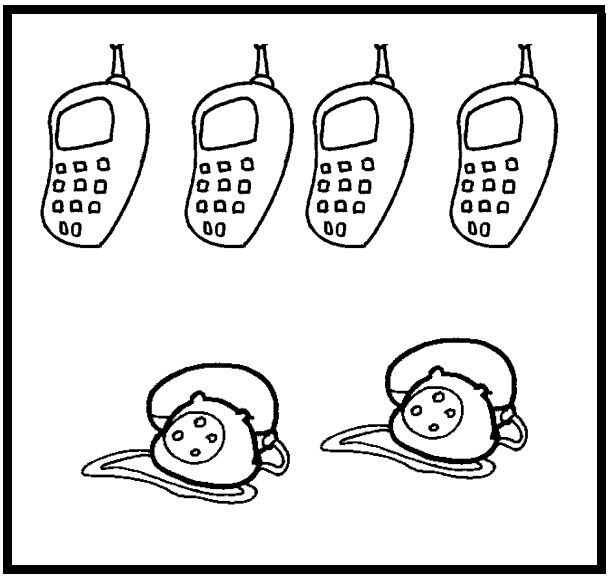

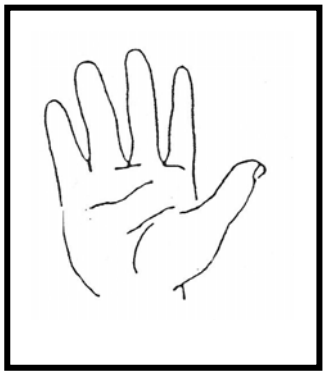

5

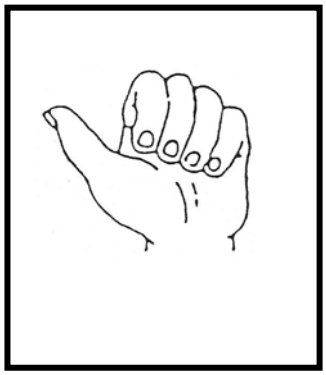

E

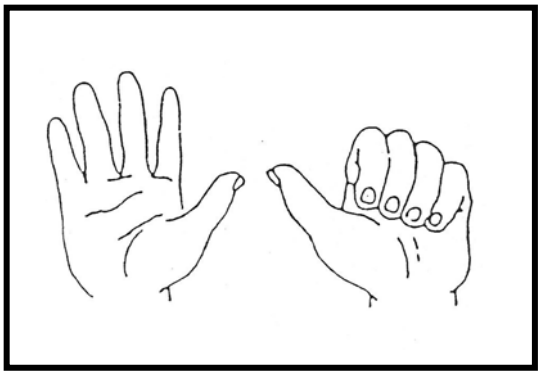

1 FA 6

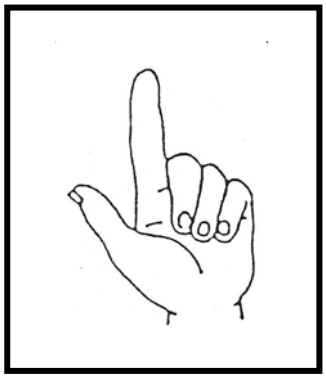

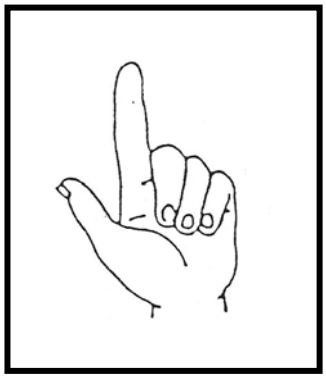

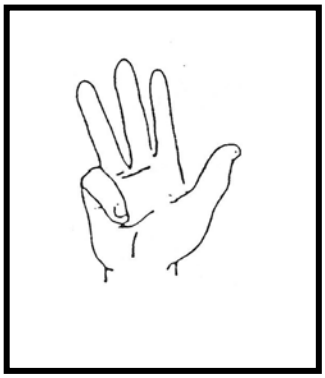

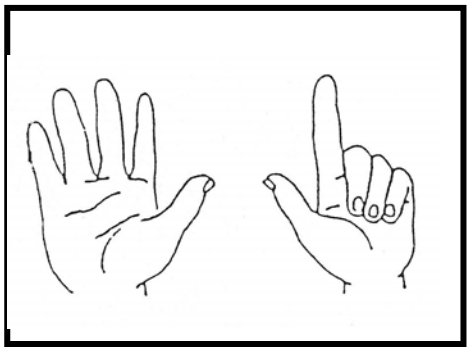

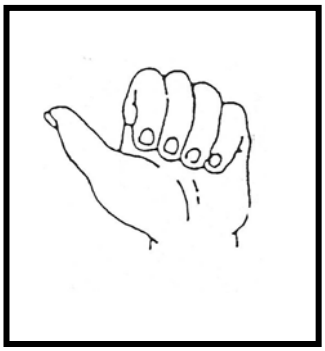

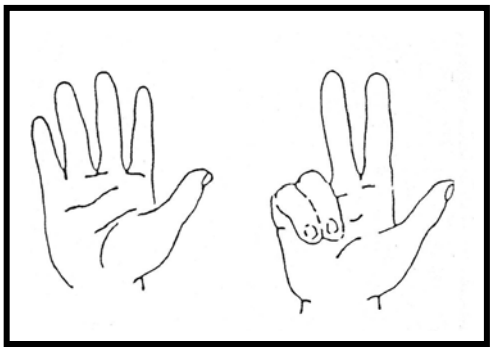

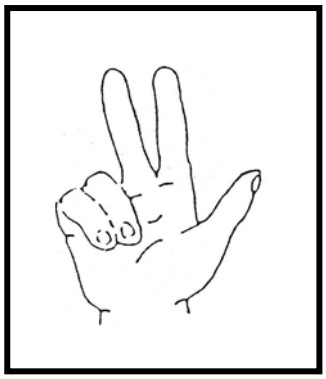

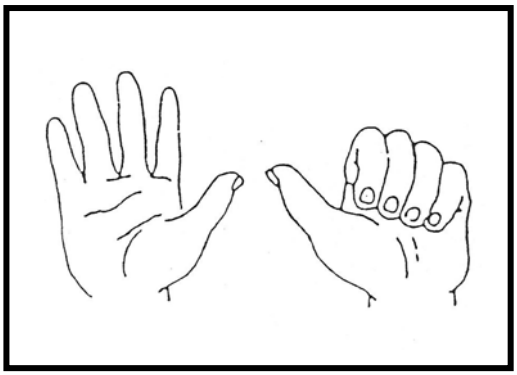

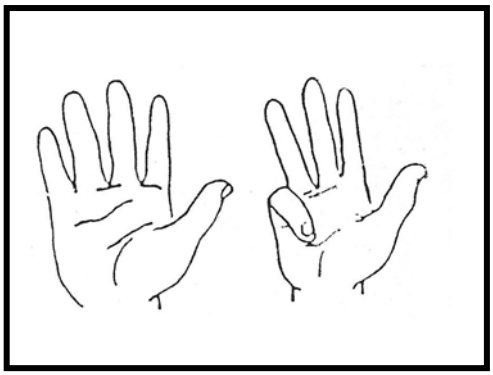

5 + 1 =	
3 + 4 =	
5 + 1 =	
2 + 1 =	
2 + 6 =	
0 + 4 =	
3 + 2 =	
1 + 1=	
3 + 5=	
7 + 2=	

OSSERVA E CONTA

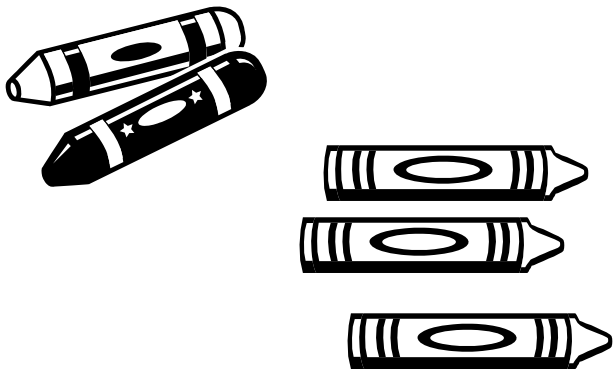	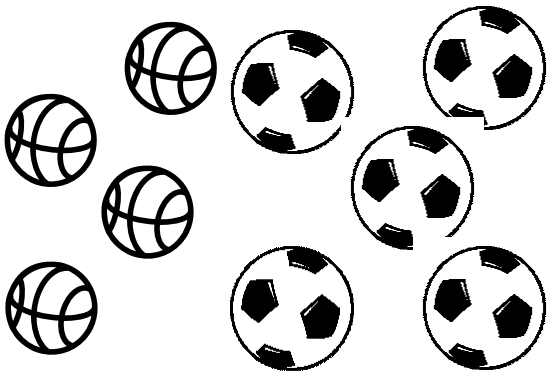
……+……=	……+……=
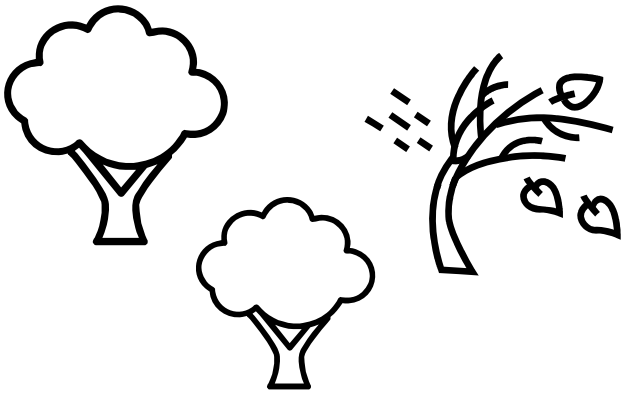	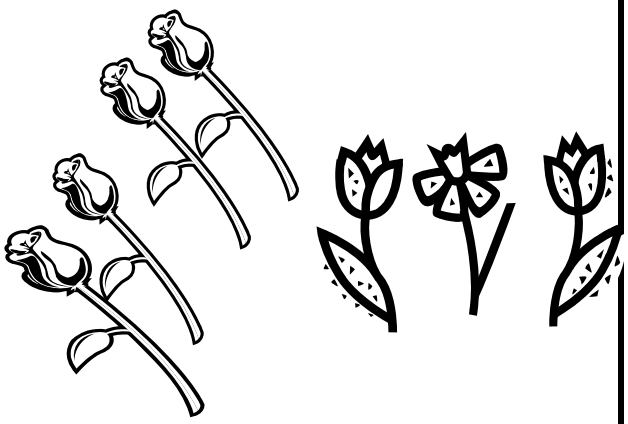
……+……=	……+……=
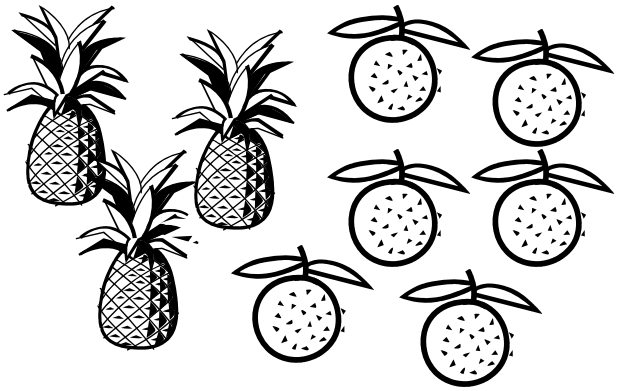	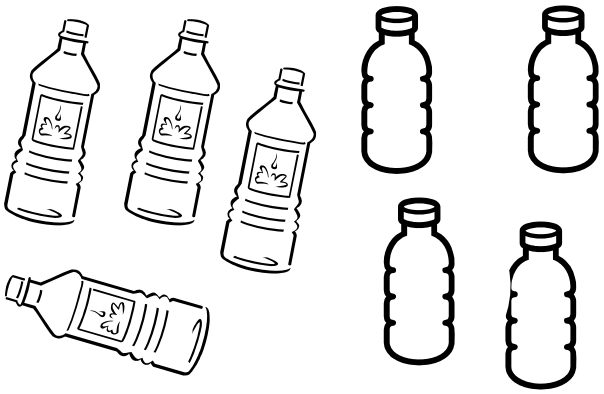
……+……=	……+……=

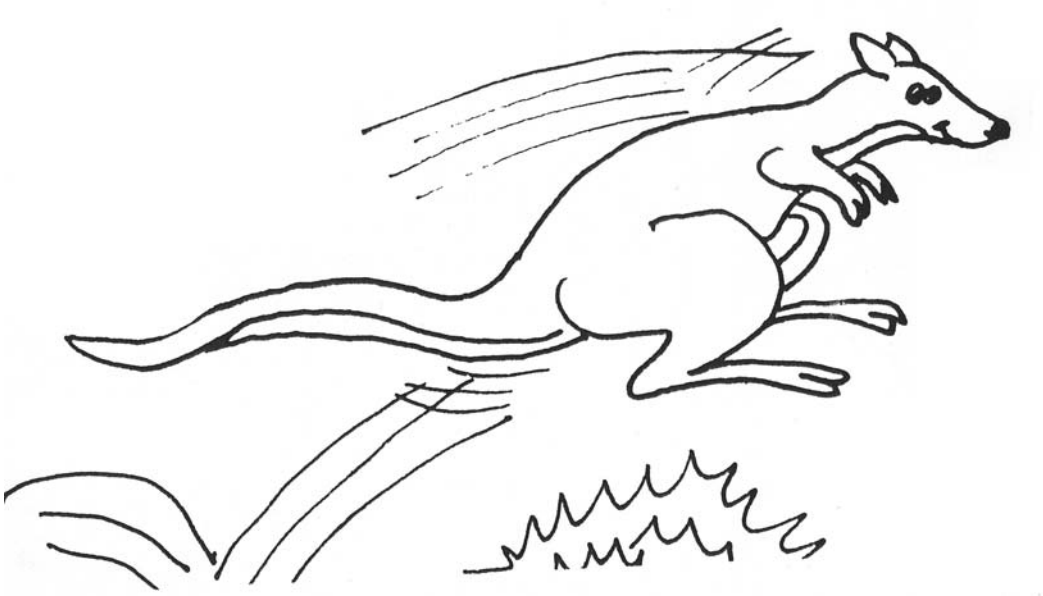

ARTURINA CANGURINA

ARTURINA CANGURINA
ERA PROPRIO BIRICHINA:
TUTTO IL GIORNO VOLEVA SALTARE
E LA MAMMA FACEVA ARRABBIARE.
LEI SALTAVA DI SOPRA E DI SOTTO
E OGNI OGGETTO, ALLA SERA, ERA ROTTO.
DISSE UN GIORNO IL SUO PAPA':
-D'ORA IN POI SALTERAI LA'.
ARTURINA CHIESE :- DOVE?
- SEMPRE AVANTI !- LEI RISPOSE.
- COME FACCIO?, DIMMELO, SU.
- GUARDA AVANTI E NON SBAGLIERAI PIU'.

Fai saltare Arturina

0 1 2 3 4 5 6 7 8 9

0 1 2 3 4 5 6 7 8 9

0 1 2 3 4 5 6 7 8 9

0 1 2 3 4 5 6 7 8 9

0 1 2 3 4 5 6 7 8 9

0 1 2 3 4 5 6 7 8 9

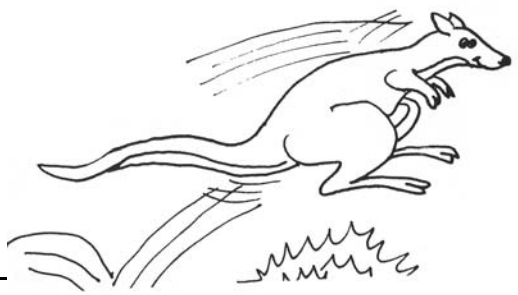

AVANTI CON ARTURINA

0 1 2 3 4 5 6 7 8 9

3 + **4** + **1** =

0 1 2 3 4 5 6 7 8 9

5 + **2** + **2** =

0 1 2 3 4 5 6 7 8 9

4 + **1** + **3** =

0 1 2 3 4 5 6 7 8 9

3 + **2** + **4** =

0 1 2 3 4 5 6 7 8 9

2 + **2** + **2** =

0 1 2 3 4 5 6 7 8 9

0 1 2 3 4 5 6 7 8 9

0 1 2 3 4 5 6 7 8 9

0 1 2 3 4 5 6 7 8 9

0 1 2 3 4 5 6 7 8 9

0 1 2 3 4 5 6 7 8 9

0 1 2 3 4 5 6 7 8 9

0 1 2 3 4 5 6 7 8 9

0 1 2 3 4 5 6 7 8 9.

RIEMPI IL CESTO
CON **4** MELE

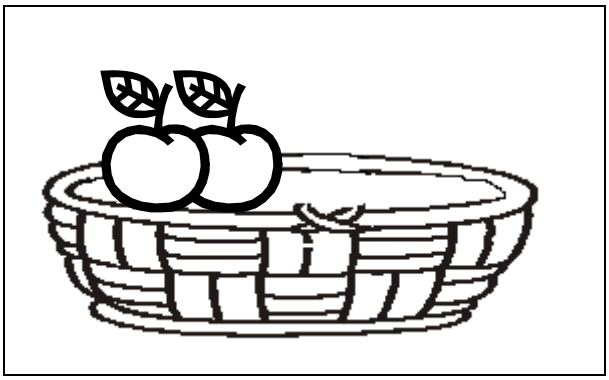

2 + …. = 4

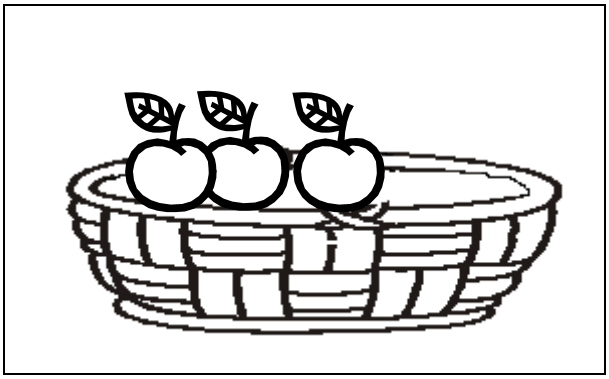

3 + …. = 4

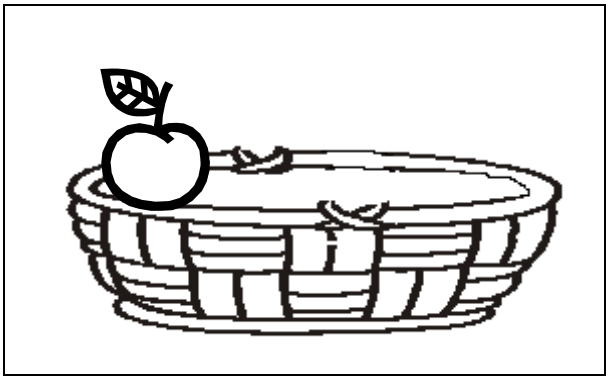

1 + …. = 4

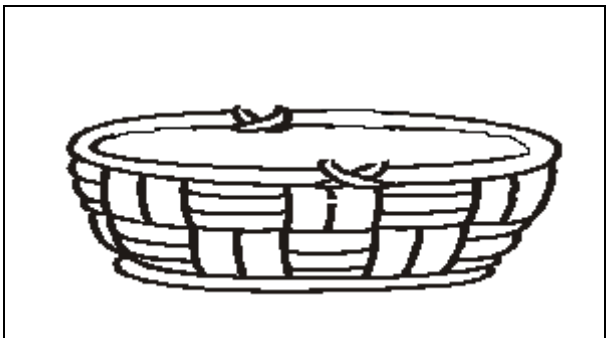

0 + …. = 4

RIEMPI IL CESTO
CON **3** MELE

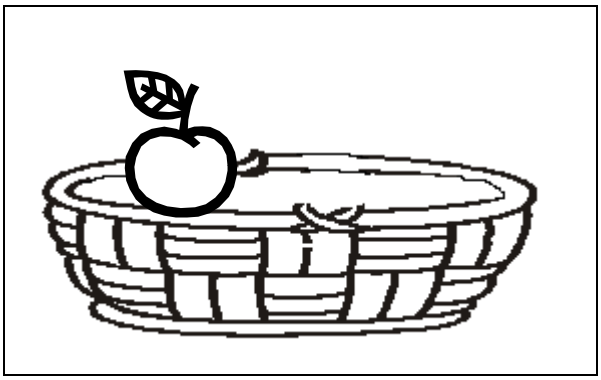

1 + …..= 3

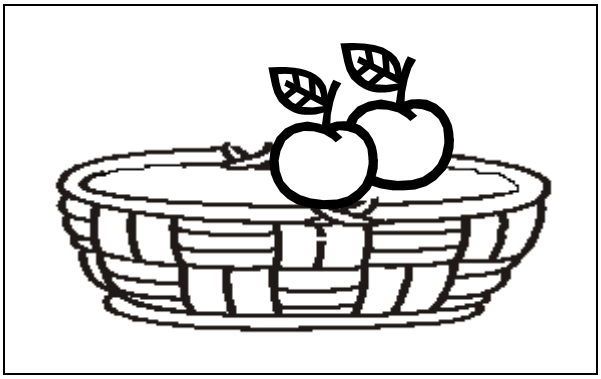

2 + …..= 3

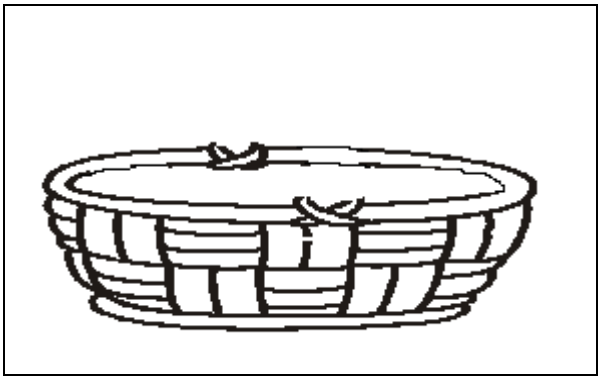

0 +……..= 3

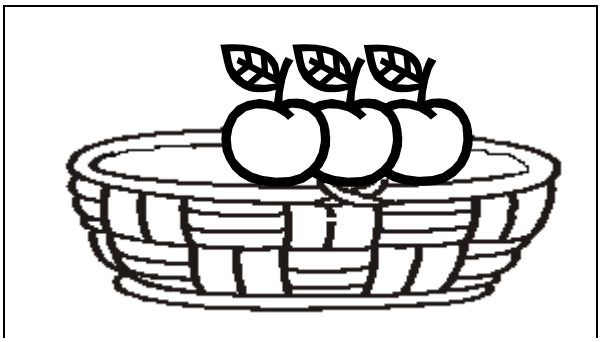

3 + …..= 3

RIEMPI IL SACCO CON 5 PALLINE

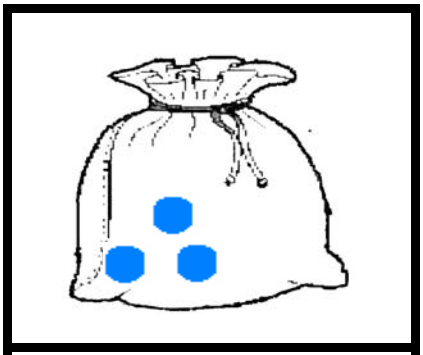

3 + …..= 5

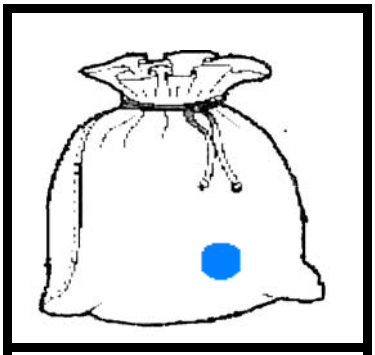

1 + …. = 5

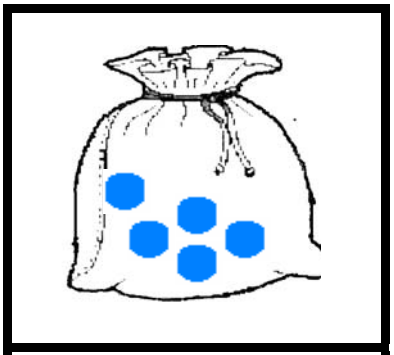

5 + …. = 5

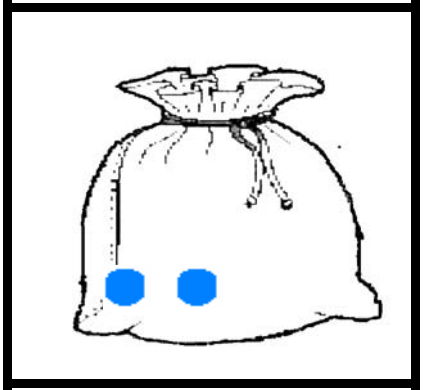

2 + …. = 5

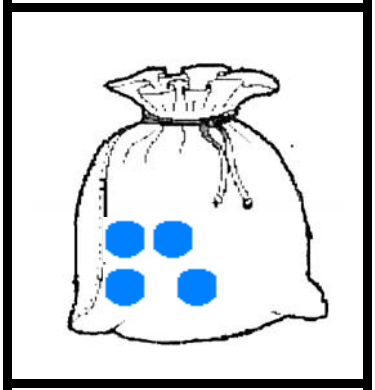

4 + …. = 5

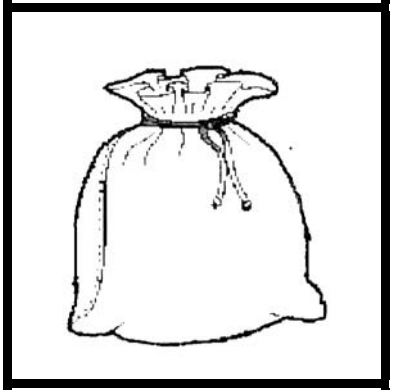

0 + …. = 5

RIEMPI IL SACCO CON 6 PALLINE

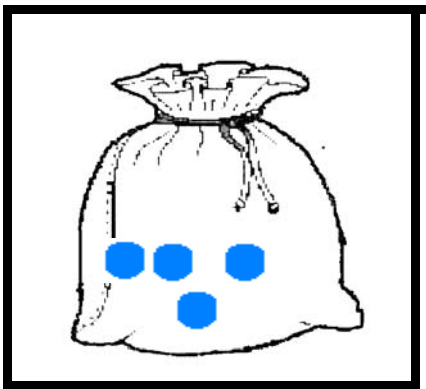

4 + …..= 6

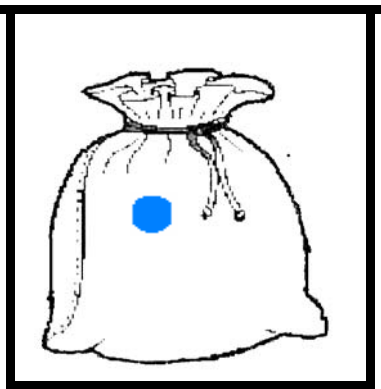

1 + …. = 6

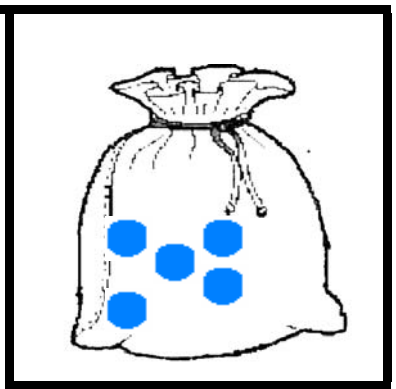

5 + …. = 6

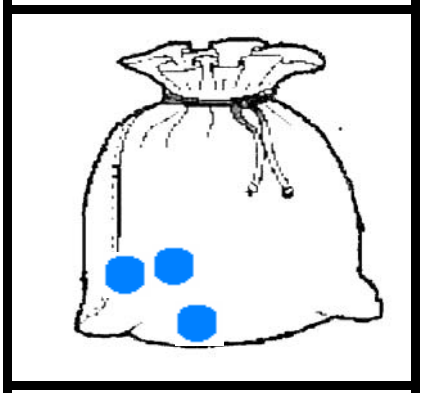

3 + …. = 6

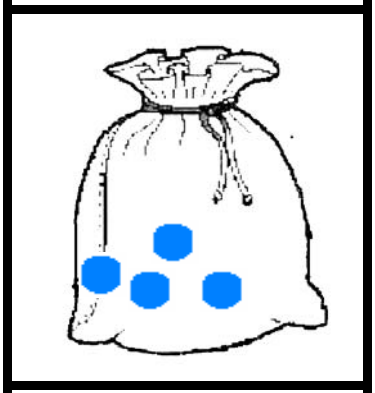

4 + …. = 6

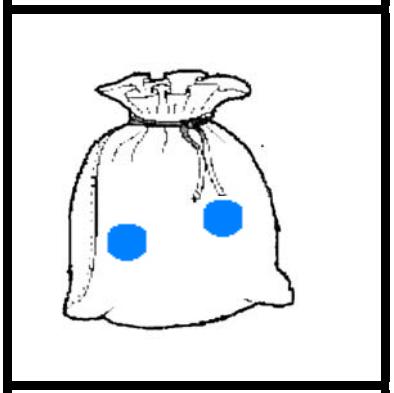

2 + …. = 6

RIEMPI IL SACCO CON 7 PALLINE

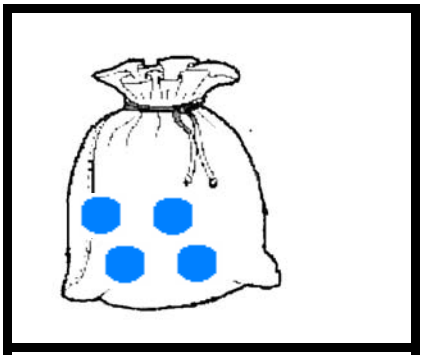

4 + …..= 7

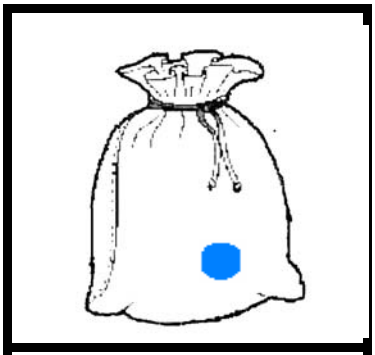

1 + …. = 7

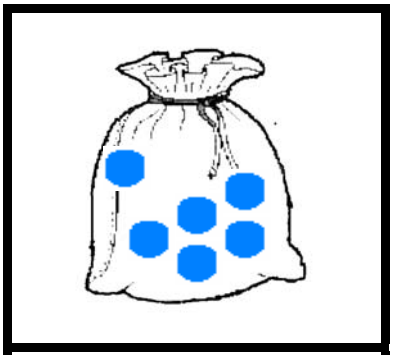

6 + …. = 7

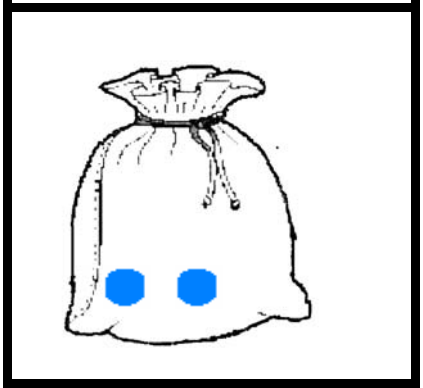

2 + …. = 7

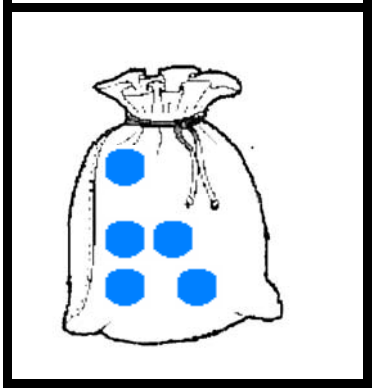

5 + …. = 7

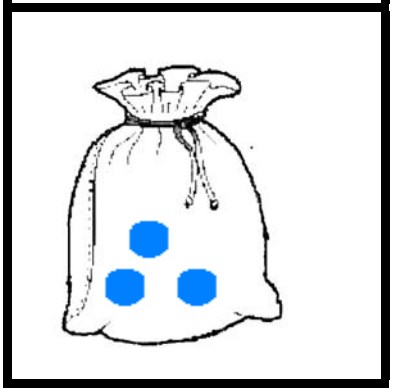

3 + …. = 7

RIEMPI IL SACCO CON 8 PALLINE

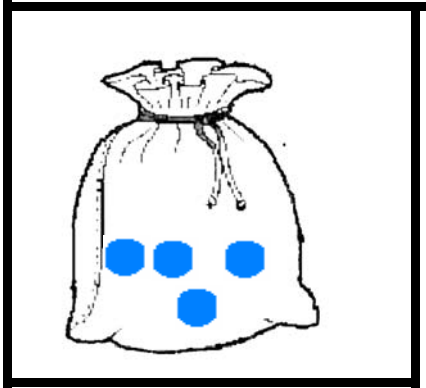

4 + …..= 8

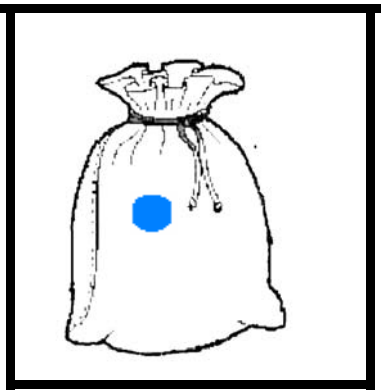

1 + …. = 8

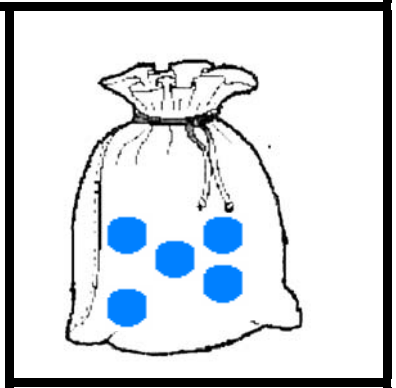

5 + …. = 8

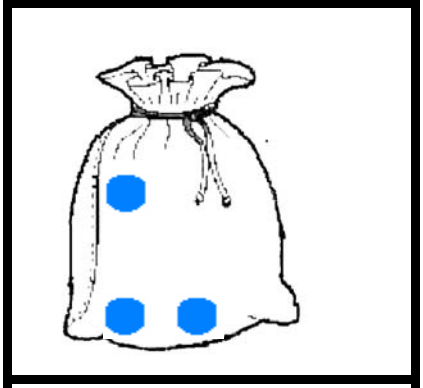

3 + …. = 8

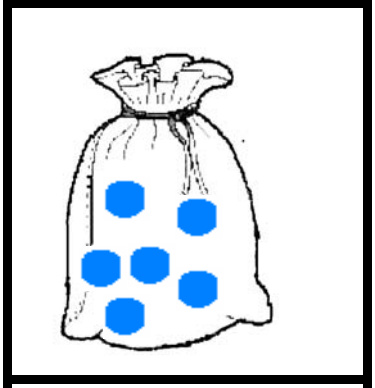

6 + …. = 8

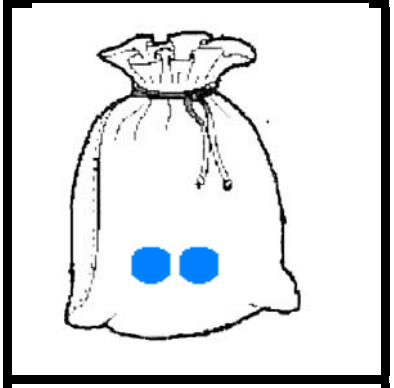

2 + …. = 8

RIEMPI IL SACCO CON 9 PALLINE

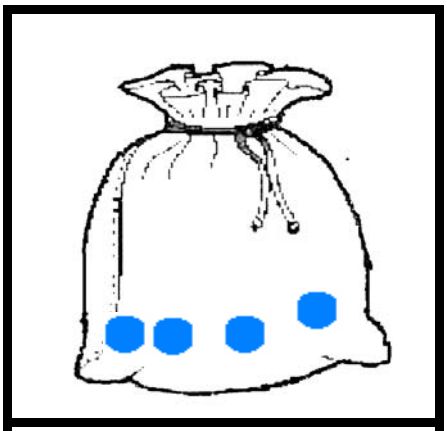

4 + …..= 9

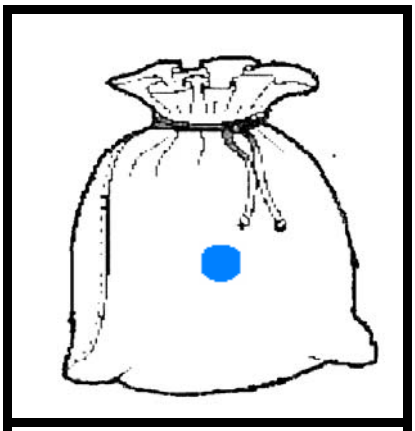

1 + …. = 9

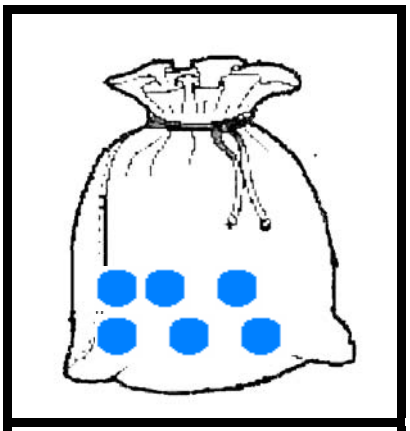

6 + …. = 9

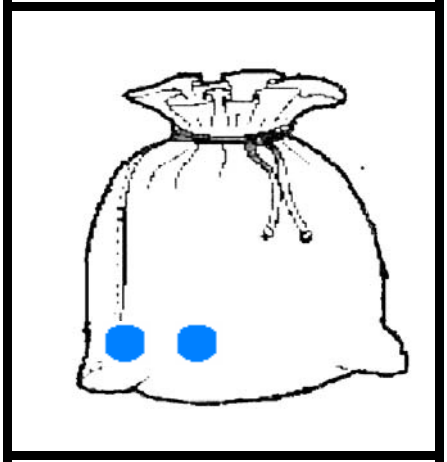

2 + …. = 9

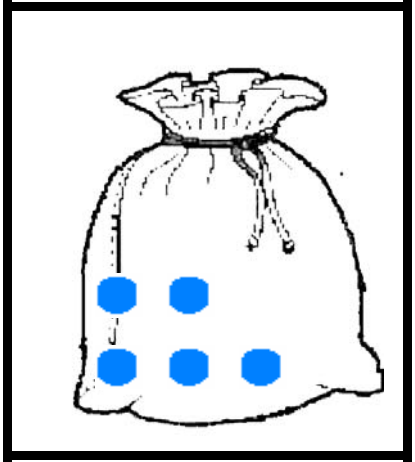

5 + …. = 9

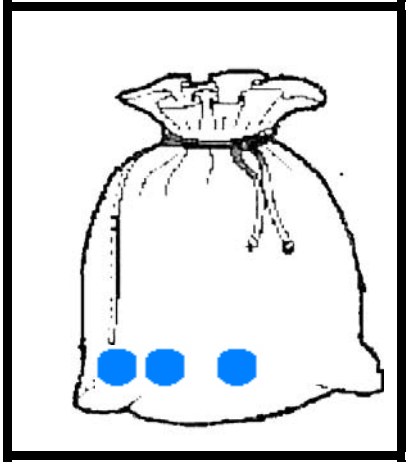

3 + …. = 9

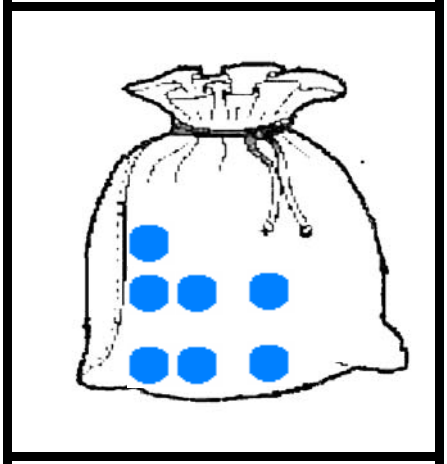

7 + …..= 9

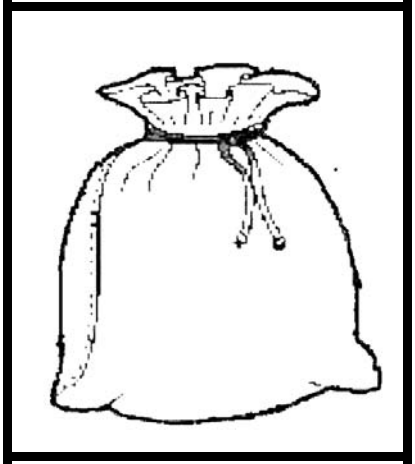

0 + …. = 9

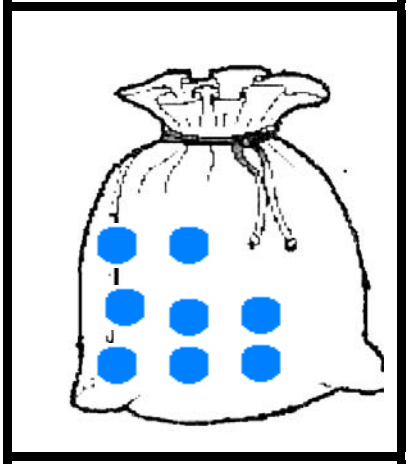

8 + …. = 9

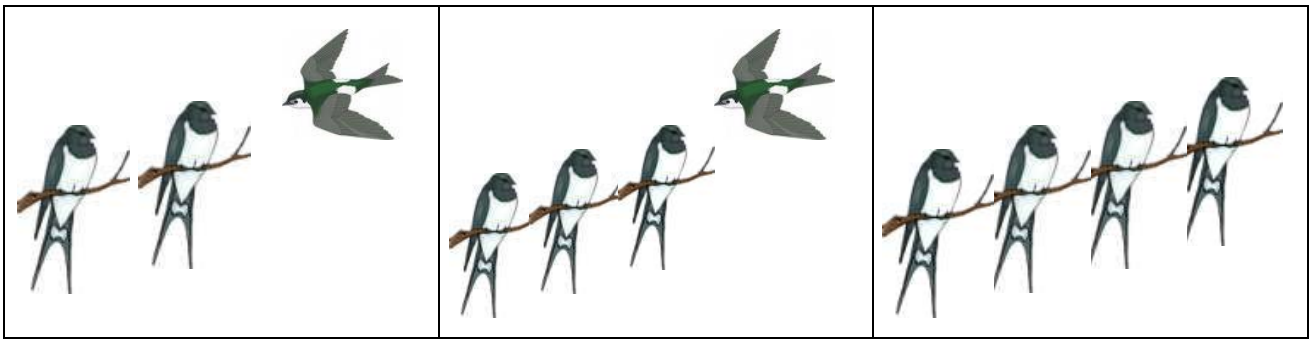

2 +1 **+1** **= 4**

4 + 2 + 1 =…….

3 + 2 + 2 =…….

5 + 1 + 2 =…….

4 + 2 + 3 =…….

1 + 2 + 3 =…….

5 + 2 + 2 =…….

3 + 3 + 3 =…….

4 + 5 + 0 =…….

4 + 3 + 1 =…….

4 + 4 + 1 =…….

1 + 6 + 1 =…….

6 + 0 + 2 =…….

4 + 3 + 2 =…….

5 + 4 + 0 =…….

1 + 3 + 4 =…….

7 + 1 + 1 =…….

3 + 1 + 2 =…….

2 + 0 + 2 =…….

5 + 0 + 3 =…….

7 + 0 + 2 =…….

5 + 2 + 2 =…….

6 + 1 + 2 =…….

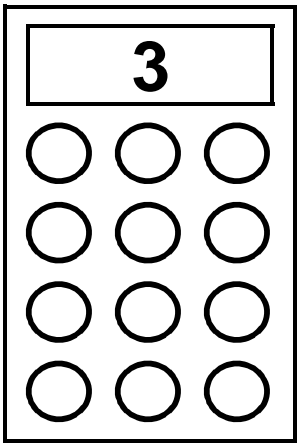

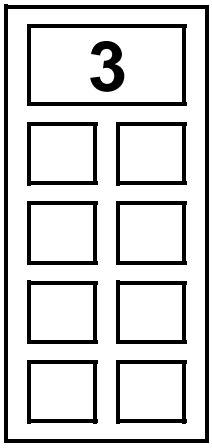

3 + 3 +3
3 + 4 + 1
6 + 2 + 1
1 + 1 + 2
3 + 2
6 + 3
4 + 4
3 + 2 + 3
1 + 2
1 + 4 + 2
2 + 2 + 2
2 + 2
4 + 3 + 0
5 + 1
1 + 0 + 4
2 +1

9
8
4
5
7
6
3

***Coppie di numeri amici**

(colorare i pallini con due colori diversi e registrare in tabella le coppie di numeri)

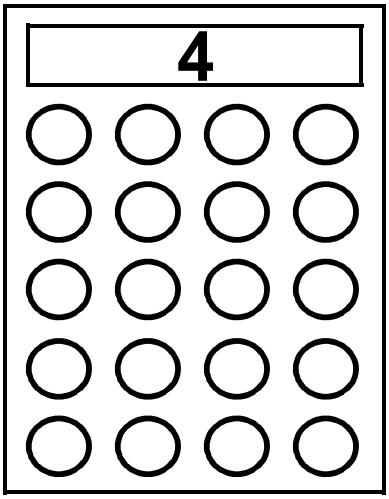

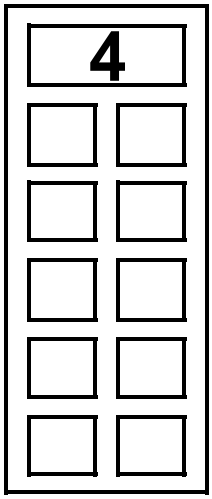

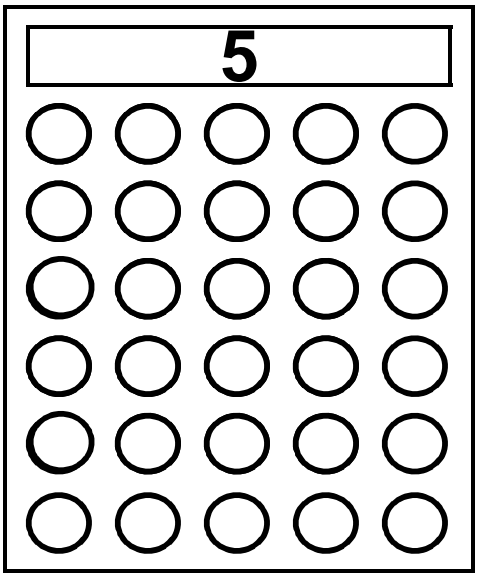

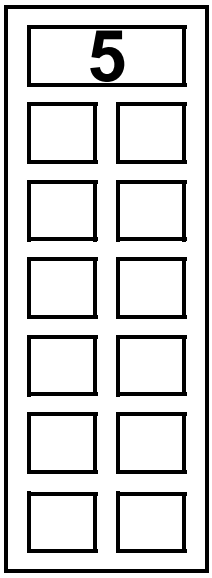

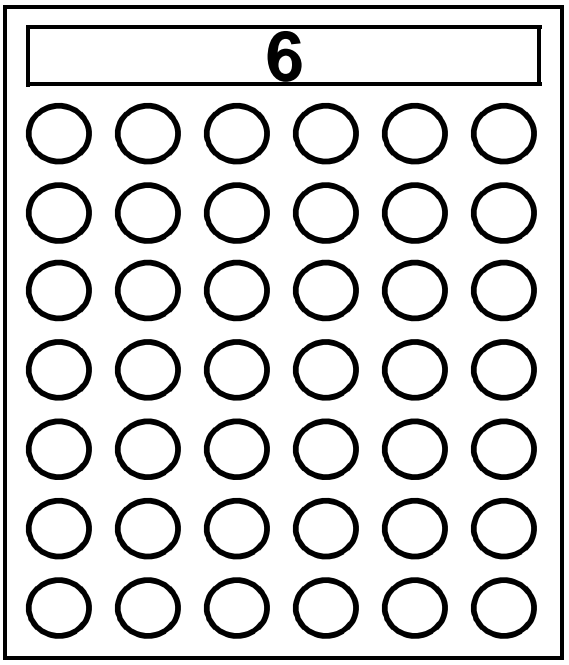
6

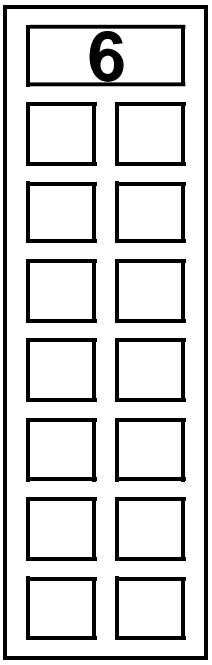
6

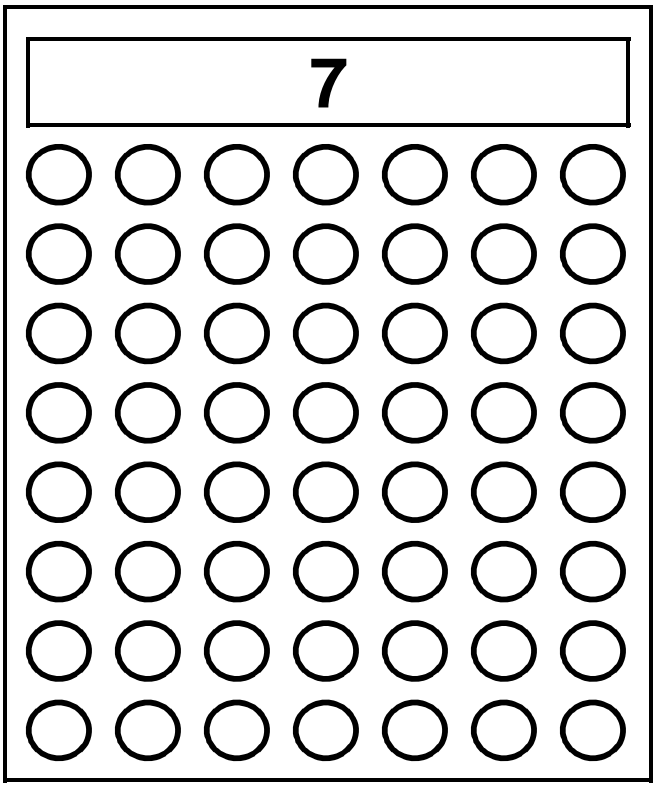
7

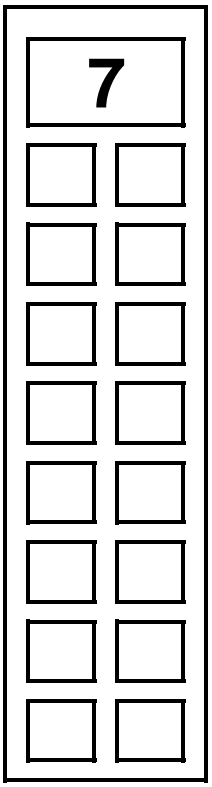
7

8

8

9

9